





Fill a Box with Chocolate— Skip Counting Techniques



Name: _____

Number of Rows 	Number of Columns 	Total Number of Chocolates



My box looks like this (draw the bars of chocolate):

Number of Rows 	Number of Columns 	Total Number of Chocolates

My box looks like this (draw the bars of chocolate):

Number of Rows 	Number of Columns 	Total Number of Chocolates

My box looks like this (draw the bars of chocolate):

Number of Rows 	Number of Columns 	Total Number of Chocolates

My box looks like this (draw the bars of chocolate):